MONEY MAGIC #3

Name: _____ Date: _____

Using a calculator, count the coins and record the amount.

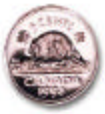	_____ cents
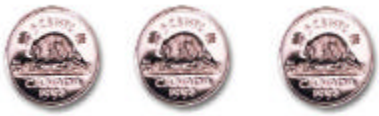	_____ cents
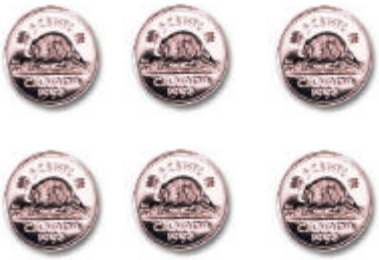	_____ cents
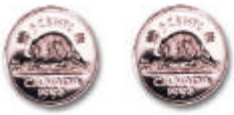	_____ cents
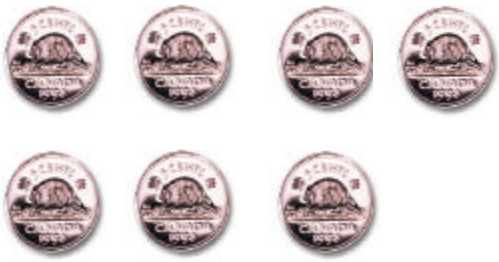	_____ cents